Ministry of Higher Education
Higher Technological Institute
Civil Engineering Department
Structural Engineering Section

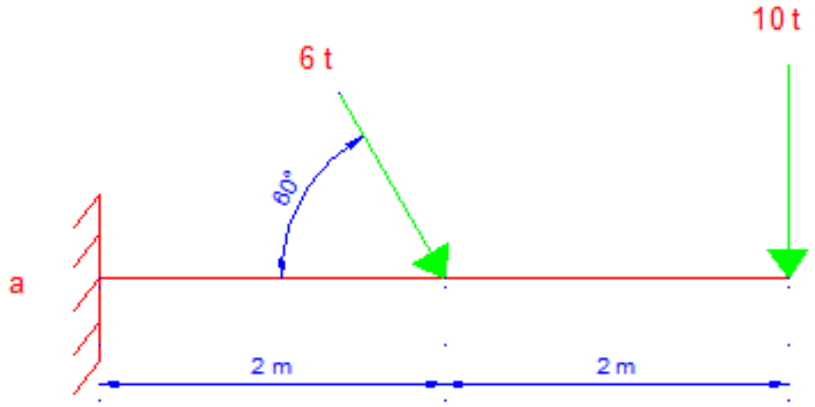

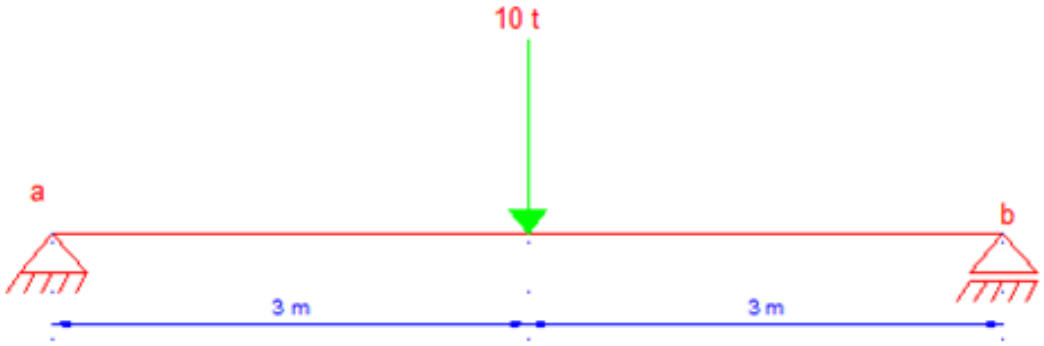

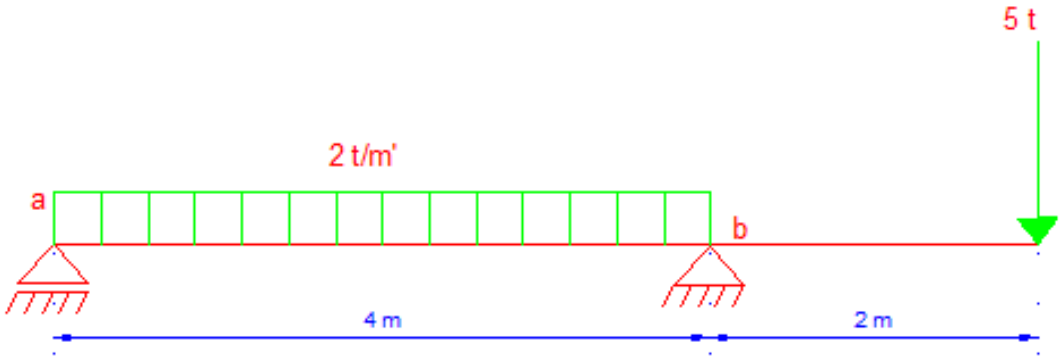

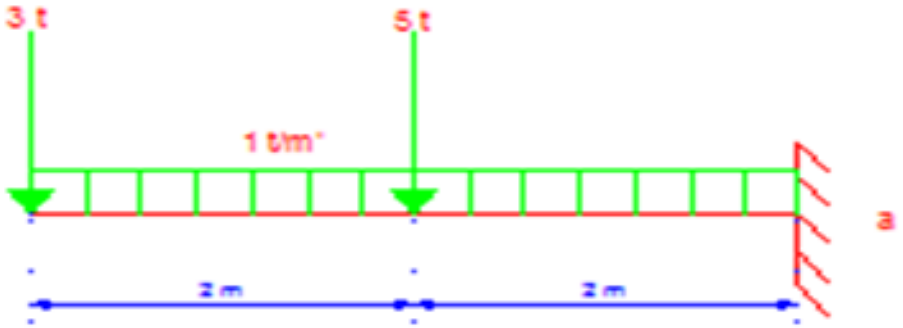

Find the reaction for the following beams.

3 t
5 t
1 t/m'
a
2 m
2 m

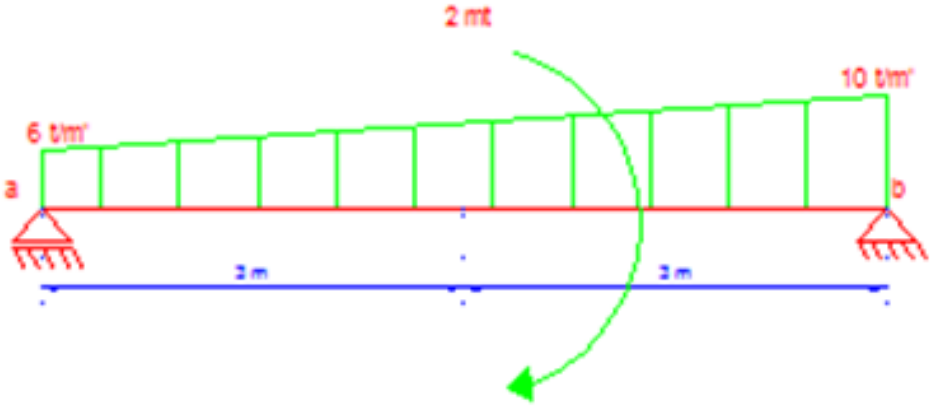
2 mt
10 t/m'
6 t/m'
a
b
2 m
2 m

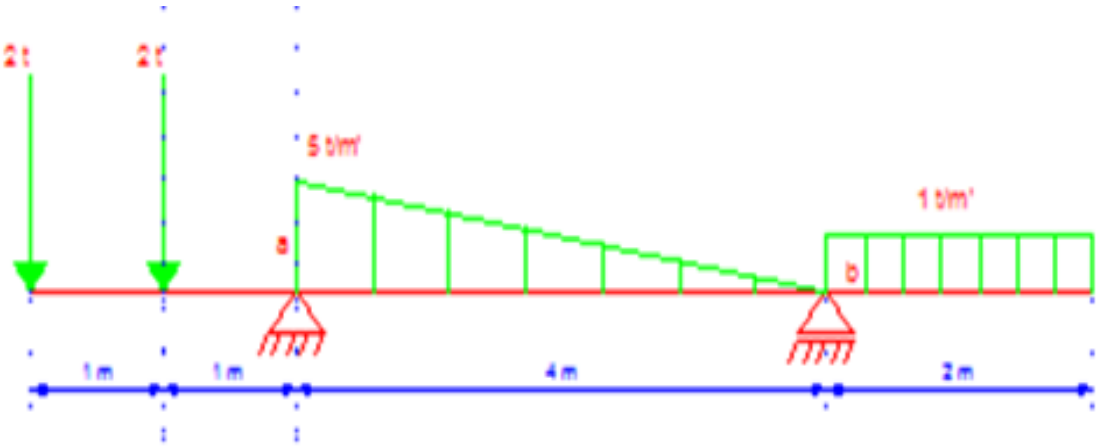
2 t
2 t
5 t/m'
1 t/m'
a
b
1 m
1 m
4 m
2 m